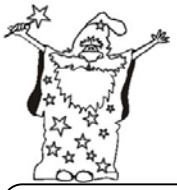

Name:_____

Be a Clock Wizard - Worksheet 3

Print the time to the nearest minute for each clock:

1.

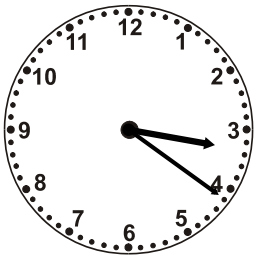

2.

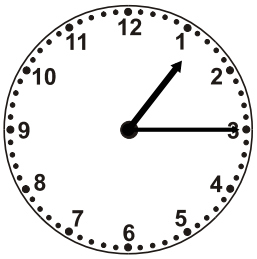

3.

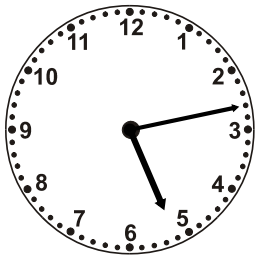

4.

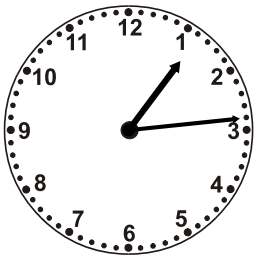

5.

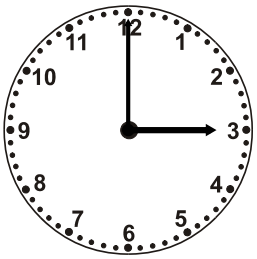

6.

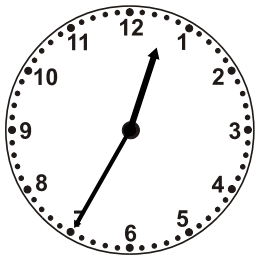

7.

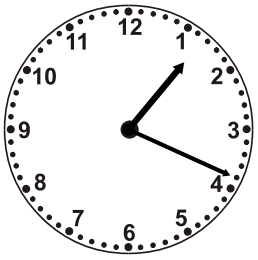

8.

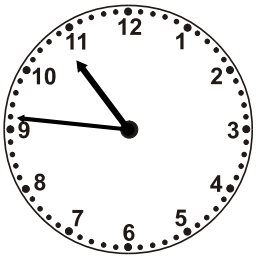

9.

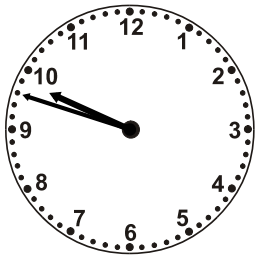

10.

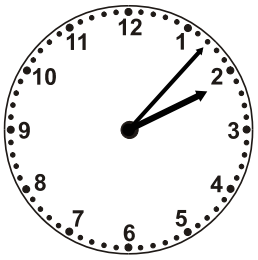

11.

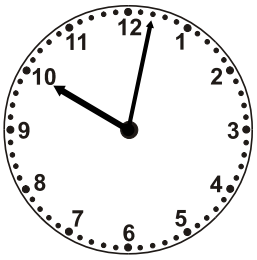

12.

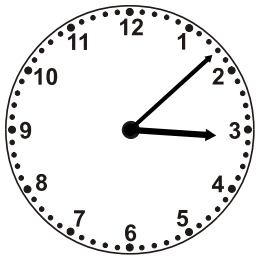

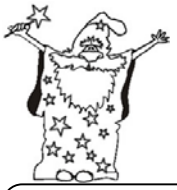

Name:_____

Be a Clock Wizard - Worksheet 3

Print the time to the nearest minute for each clock:

1.

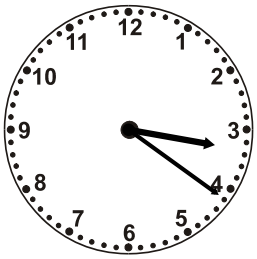

3:21

2.

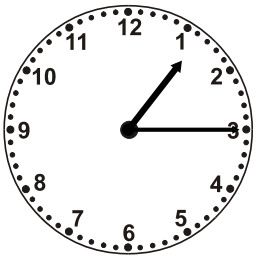

1:15

3.

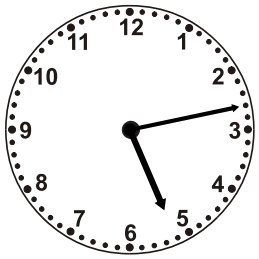

5:13

4.

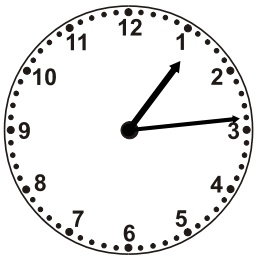

1:14

5.

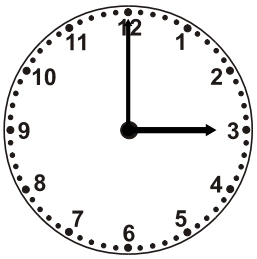

3:00

6.

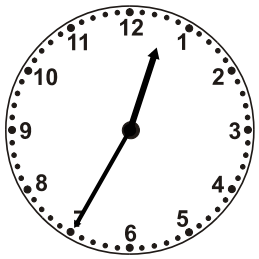

12:35

7.

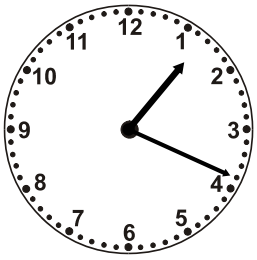

1:19

8.

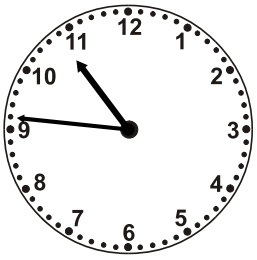

10:46

9.

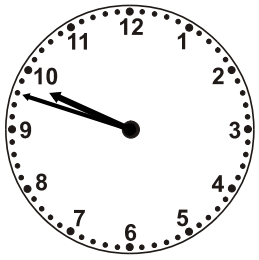

9:48

10.

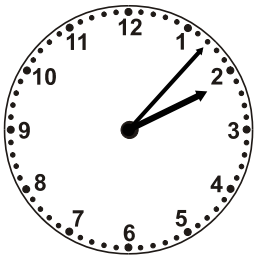

2:07

11.

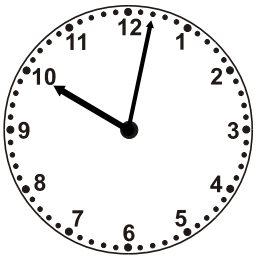

10:02

12.

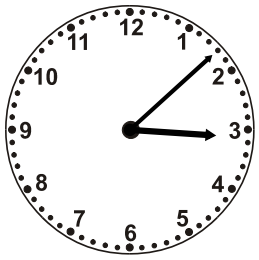

3:08