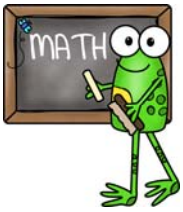

Name

How Many Sides? Vertices?

Name the Polygon and show how many sides and vertices it has.

1.

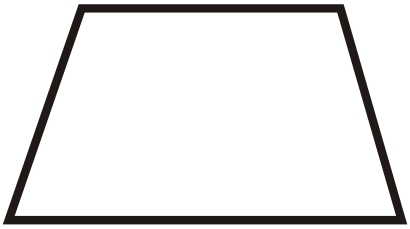

2.

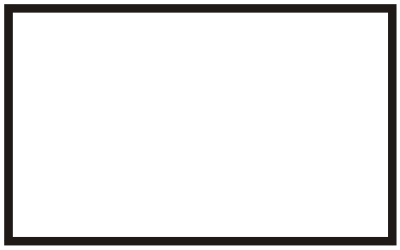

3.

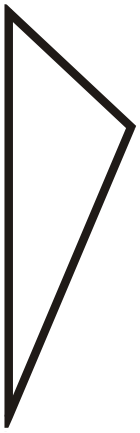

4.

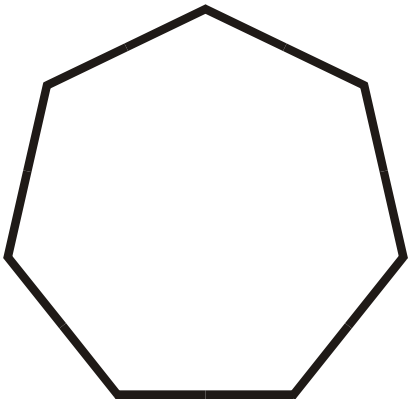

5.

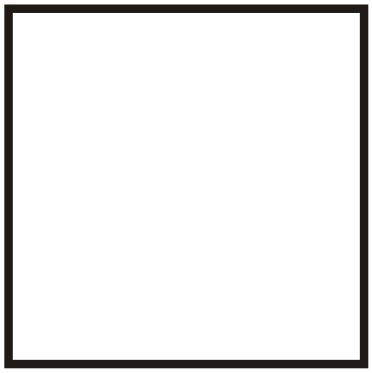

6.

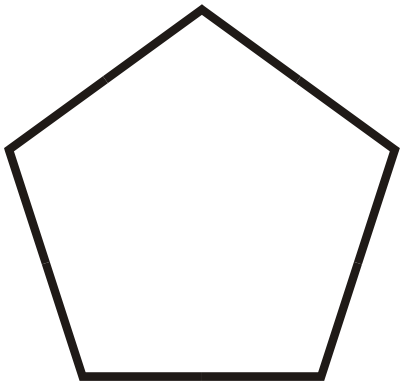