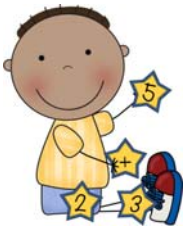

Name:

Perimeter and Area

Perimeter is the the space around the shapes. Area is the space inside the shape.

Find the area AND perimeter of each shape.

1.

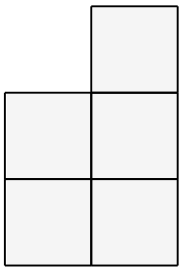

2.

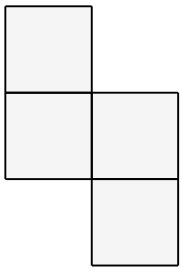

3.

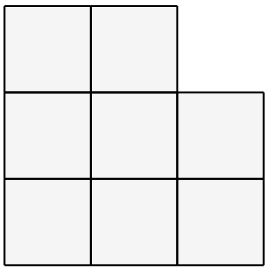

4.

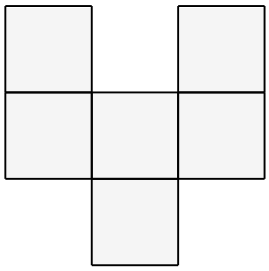

5.

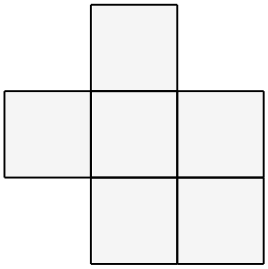

6.

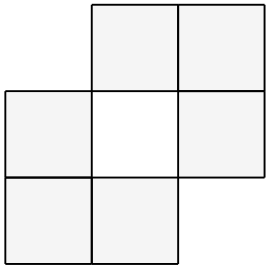

7.

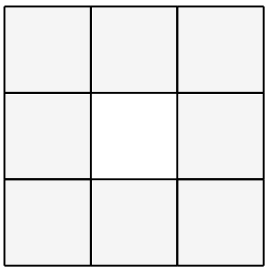

8.

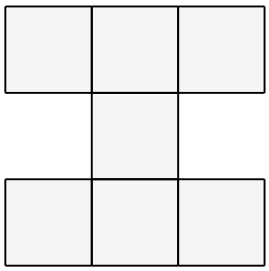

© https://worksheetplace.com Clipart: https://scrappindoodles.ca

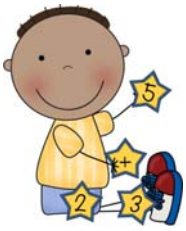

Name:

Perimeter and Area

Perimeter the the space around the shapes. Area is the space inside the shape.

Find the area AND perimeter of each shape.

1.

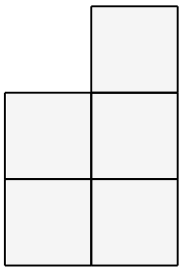

P = 10 cm A = 5 cm^2

2.

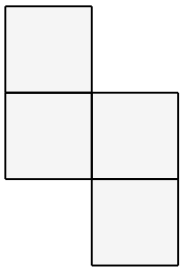

P = 10 cm A = 4 cm^2

3.

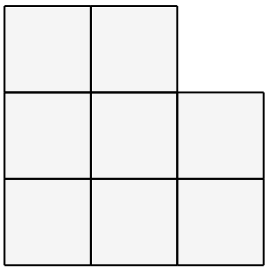

P = 12 cm A = 8 cm^2

4.

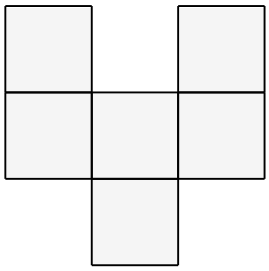

P = 14 cm A = 6 cm^2

5.

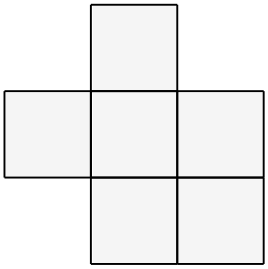

P = 12 cm A = 6 cm^2

6.

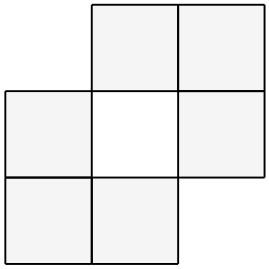

P = 12 cm A = 6 cm^2

7.

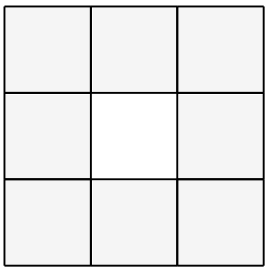

P = 12 cm A = 8 cm^2

8.

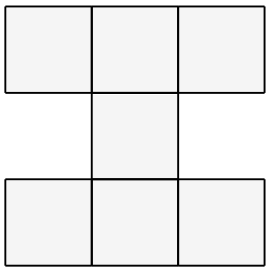

P = 16 cm A = 7 cm^2

© https://worksheetplace.com Clipart: https://scrappindoodles.ca